Missing Number Bonds of 100 Jigsaw Worksheet

Write in the missing number to make each jigsaw pair add to 100.

50			60
25		31	
	72		98
13			86
	43	19	

Can you think of two other number bonds of 100?

70	30	45	55	84	16

Knights

Missing Number Bonds of 100 Jigsaw Worksheet

Write in the missing number to make each jigsaw pair add to 100.

50			60
25		30	
	90		95
35			85
	45	20	

Can you think of two other number bonds of 100?

70 30 45 55 85 15

Mermaids

Rainbow Number Bonds of 100

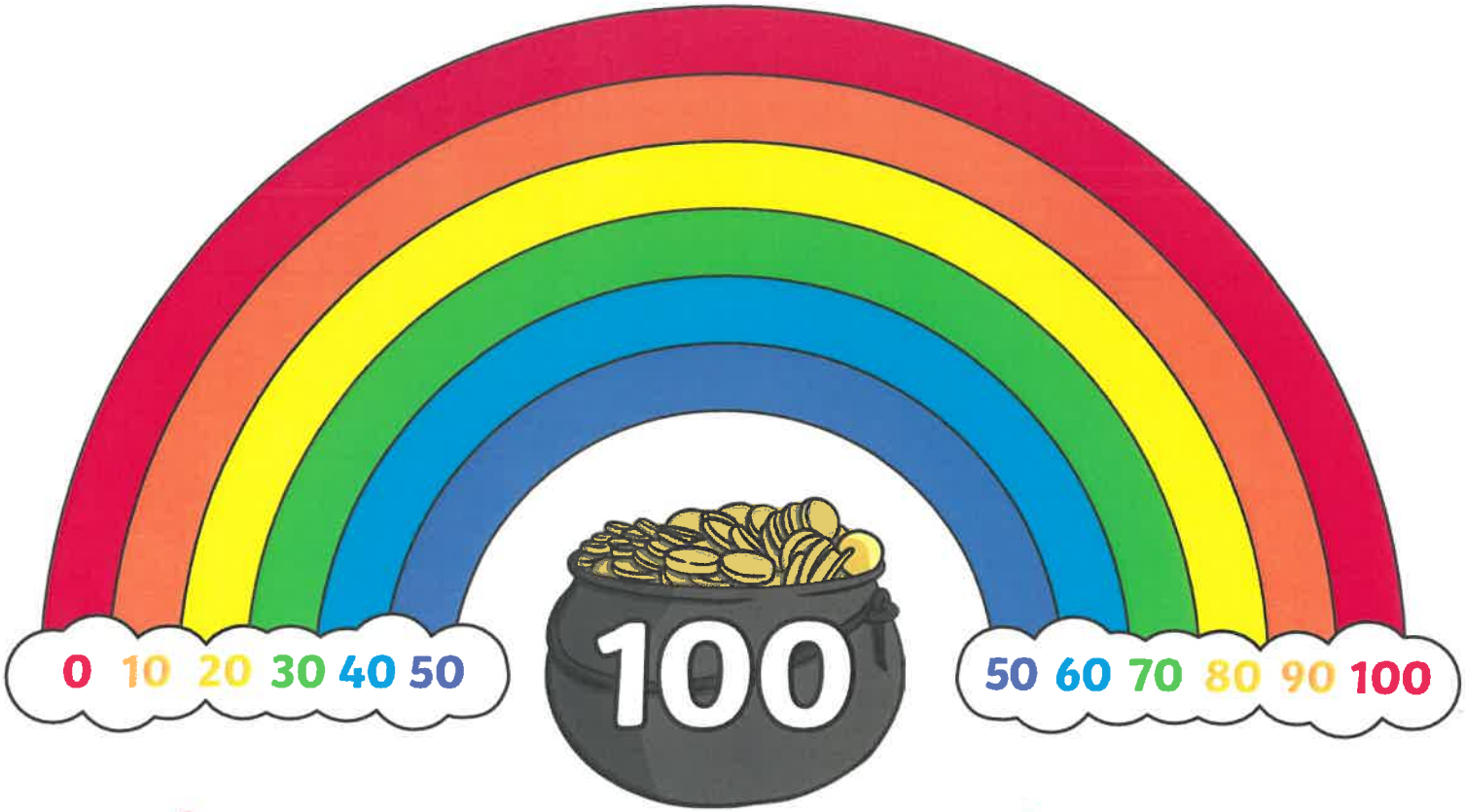

___ + ___ =

___ + ___ =

___ + ___ =

___ + ___ =

___ + ___ =

___ + ___ =

___ + ___ =

___ + ___ =

___ + ___ =

___ + ___ =

___ + ___ =

___ + ___ =

Star Number Bonds to 20

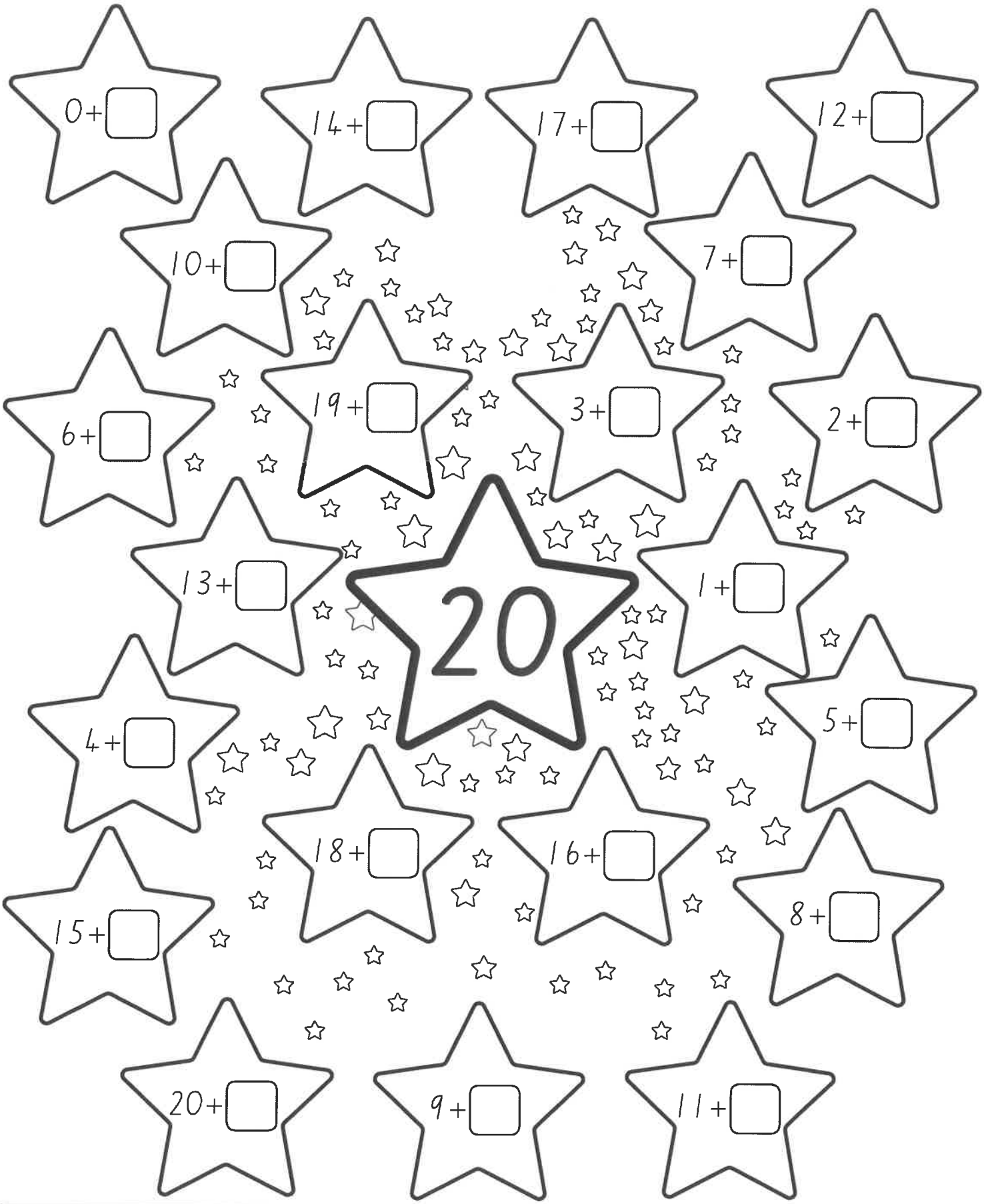

Write the missing number to make each star equal to 20.

The Very Hungry Caterpillar Number Bonds of 20

Superheroes

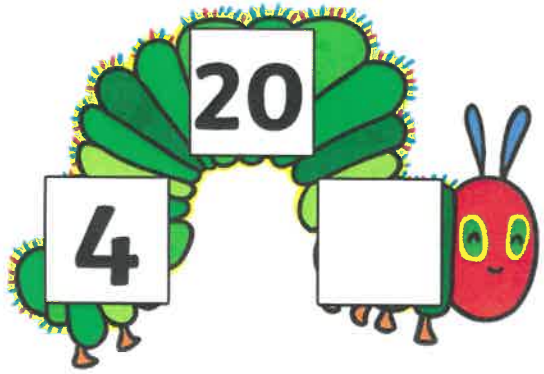

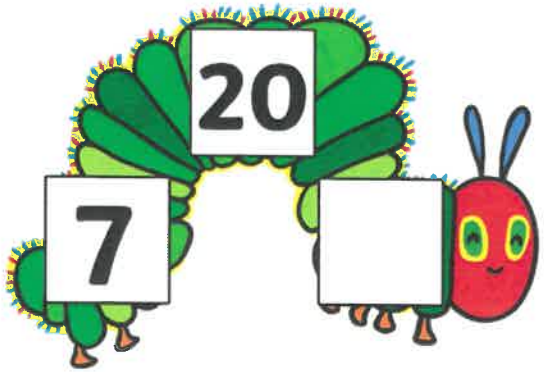

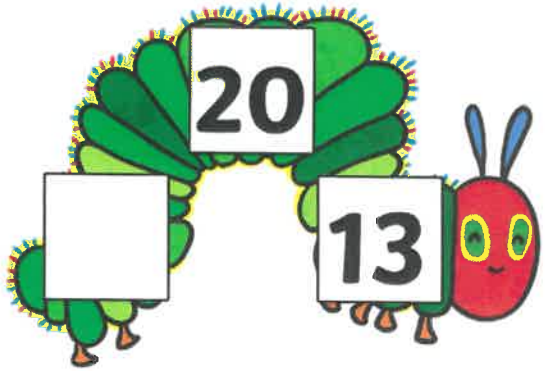

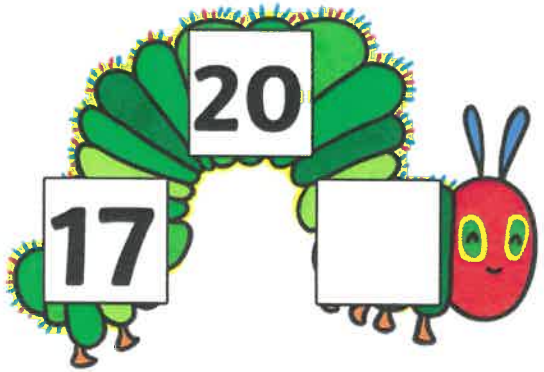

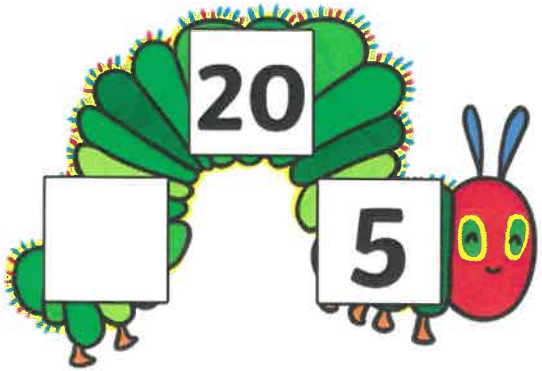

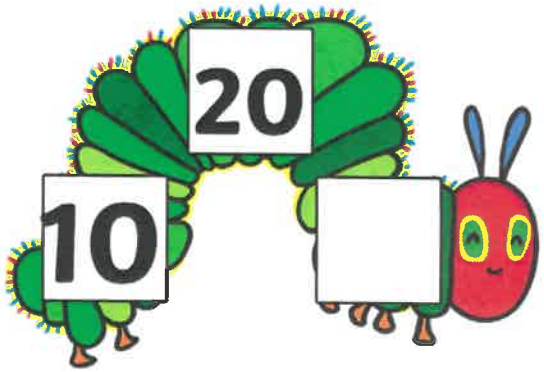

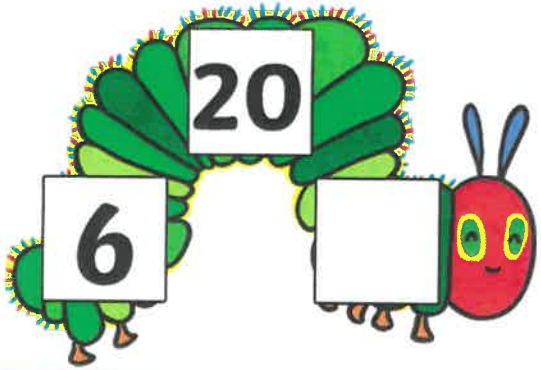

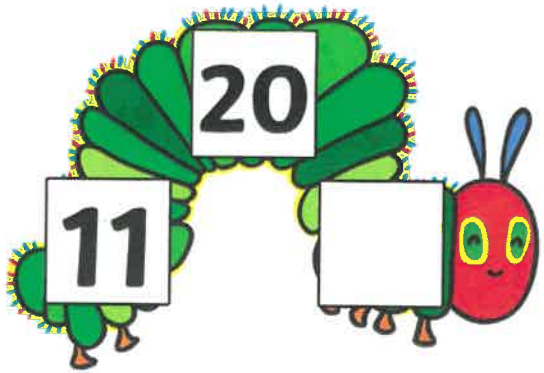

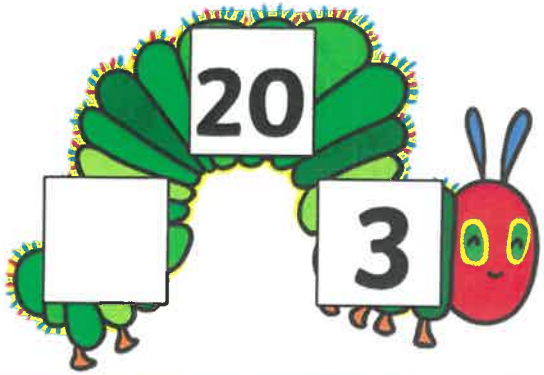

twinkl

visit twinkl.com

RAINBOW TO 10

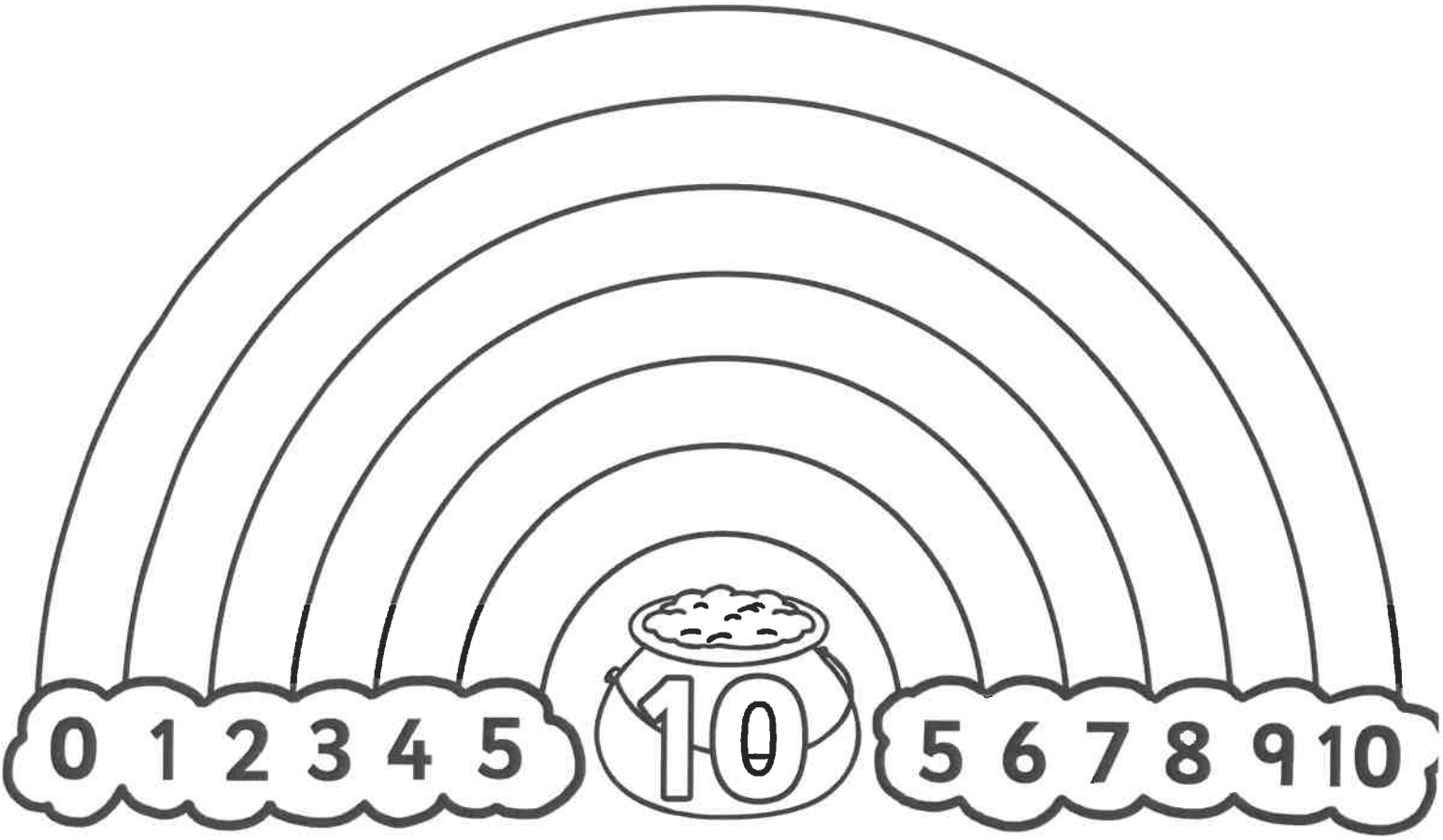

___+___=	☆ ☆	___+___=
___+___=	☆	___+___=
___+___=	☆	___+___=
___+___=	☆ ☆	___+___=
___+___=	☆	___+___=
___+___=	☆	___+___=
___+___=	☆ ☆	___+___=

Wizards

twinkl www.twinkl.co.uk