Count and Colour

Read the number and colour the correct amount of objects in each row.

3

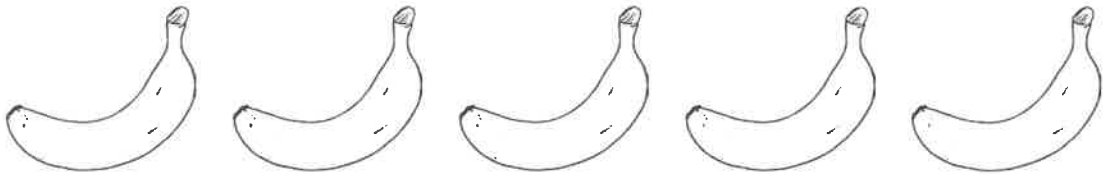

2

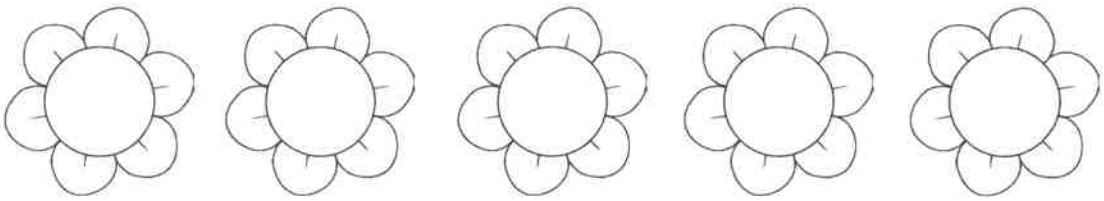

5

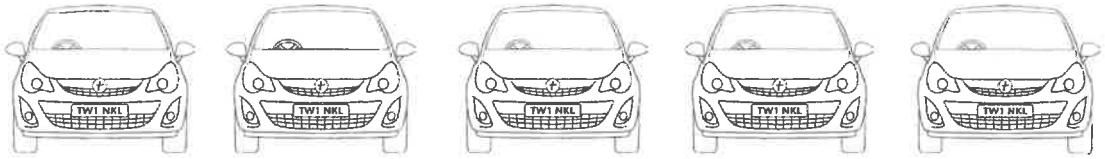

1

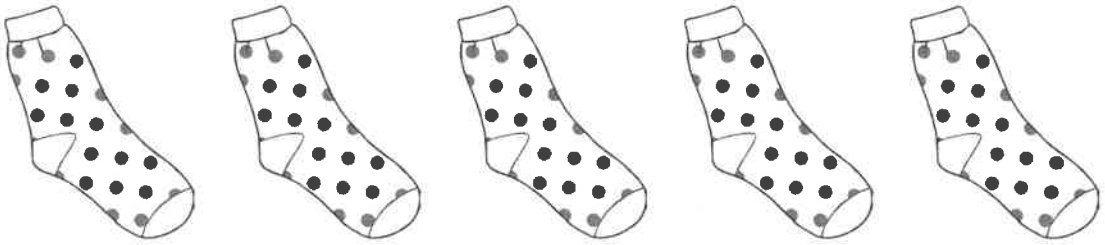

4

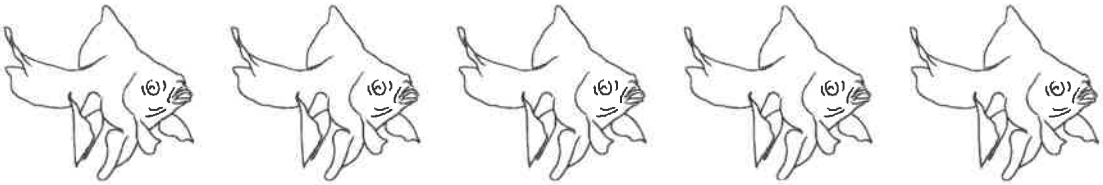

twinkl

Scan me to access 30,000 colouring sheets!

Wizards

visit twinkl.com

twinkl Quality Standard Approved

Safari Addition

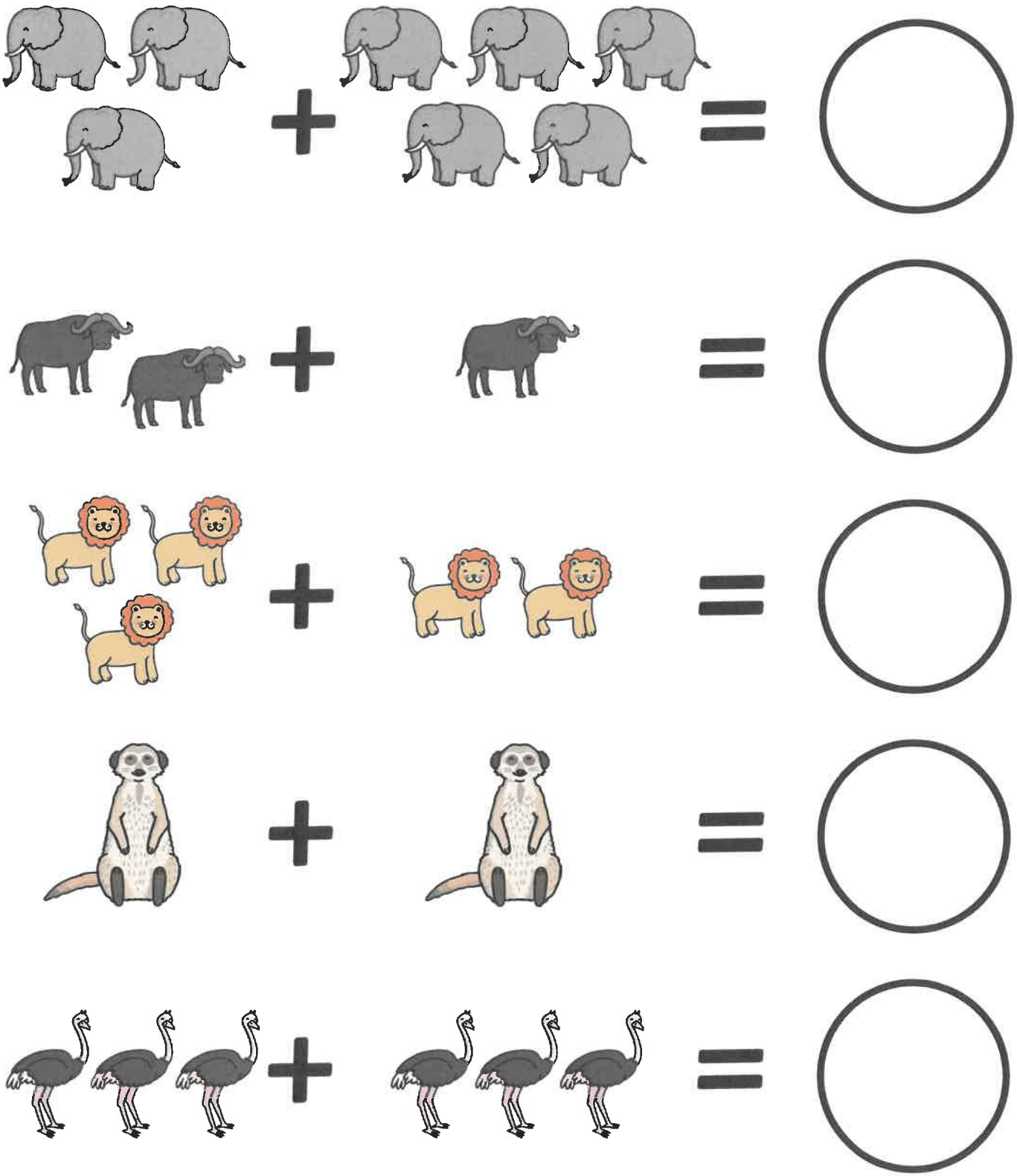

Write the answers in the circles.

Superheroes

twinkl

visit twinkl.com

twinkl Quality Standard Approved

Transport Trace, Count and Add to 20

8 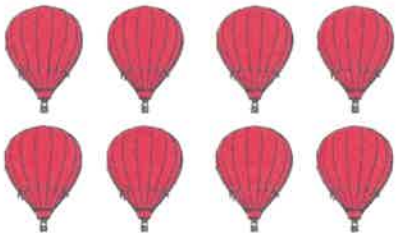 + 6 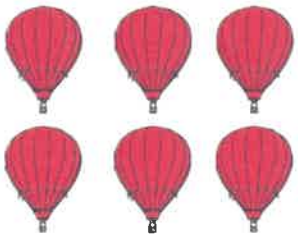 =

16 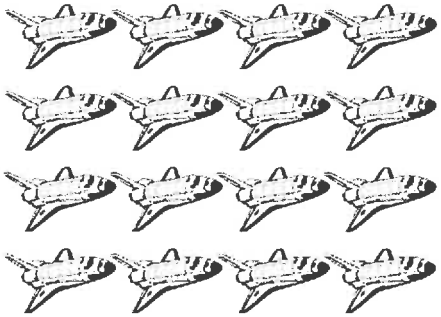 + 4 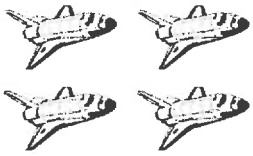 =

12 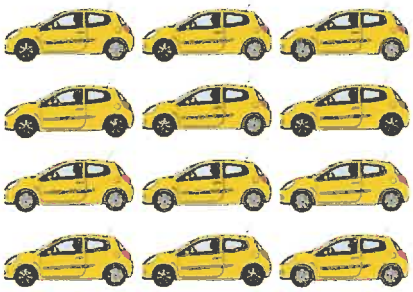 + 7 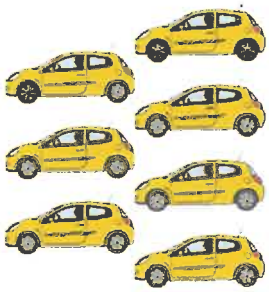 =

10 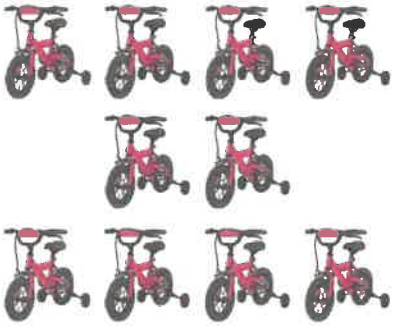 + 5 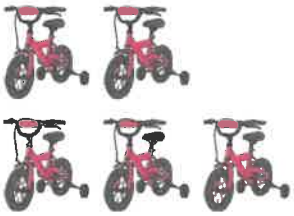 =

9 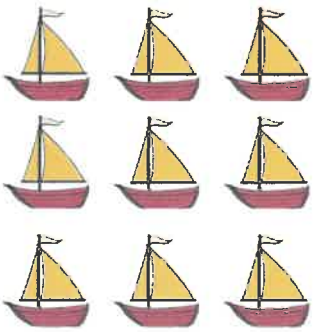 + 9 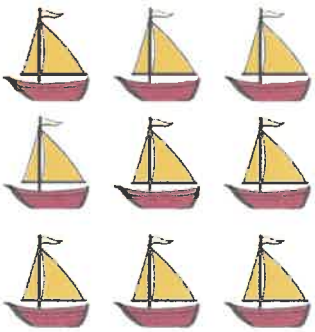 =

Addition within 20 with a Number Line

Example:	
14 + 5 = 19	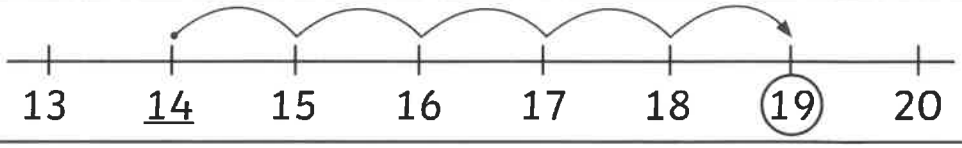

10 + 4 = ____	0 1 2 3 4 5 6 7 8 9 10 11 12 13 14 15 16 17 18 19 20
11 + 4 = ____	0 1 2 3 4 5 6 7 8 9 10 11 12 13 14 15 16 17 18 19 20
12 + 5 = ____	0 1 2 3 4 5 6 7 8 9 10 11 12 13 14 15 16 17 18 19 20
13 + 6 = ____	0 1 2 3 4 5 6 7 8 9 10 11 12 13 14 15 16 17 18 19 20
14 + ____ = 18	0 1 2 3 4 5 6 7 8 9 10 11 12 13 14 15 16 17 18 19 20
13 + ____ = 18	0 1 2 3 4 5 6 7 8 9 10 11 12 13 14 15 16 17 18 19 20
12 + ____ = 19	0 1 2 3 4 5 6 7 8 9 10 11 12 13 14 15 16 17 18 19 20

Addition within 20 with a Number Line

Example:

14 + 5 = 19	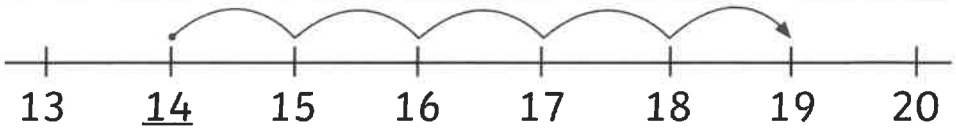

8 + 9 = ____	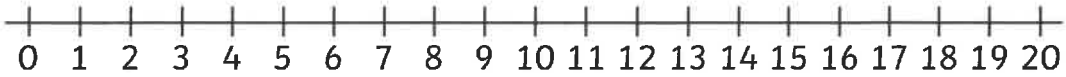
9 + 9 = ____	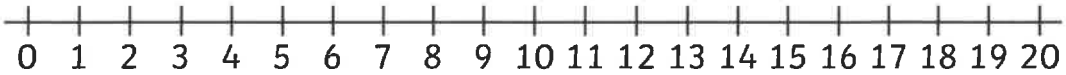
7 + 9 = ____	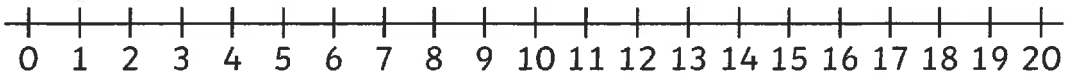
9 + 10 = ____	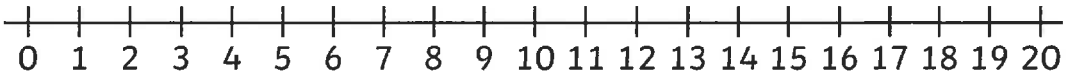
10 + ____ = 20	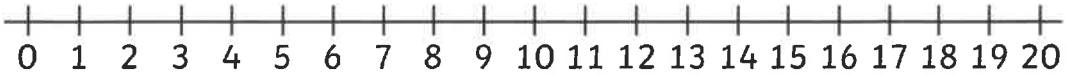
8 + ____ = 18	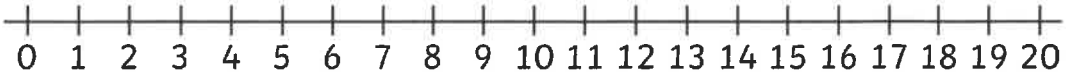
____ + 9 = 20	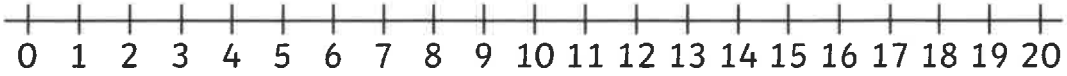