Telling the Time to Half-Past

Underneath each clock, write the time shown.

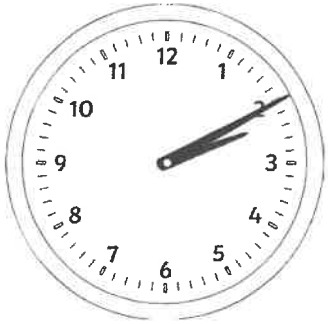

E.g. 10 minutes past 2.

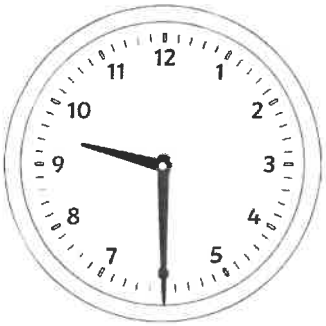

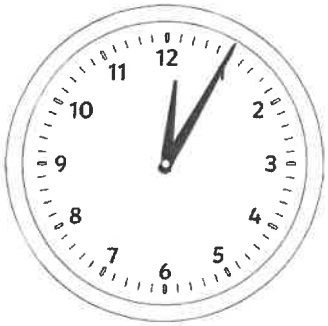

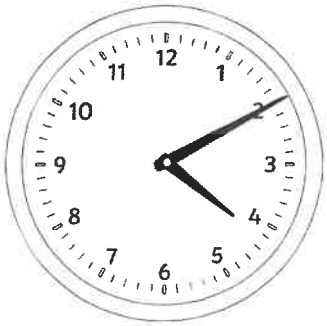

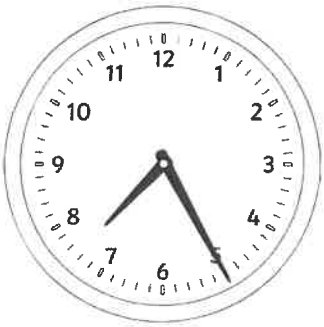

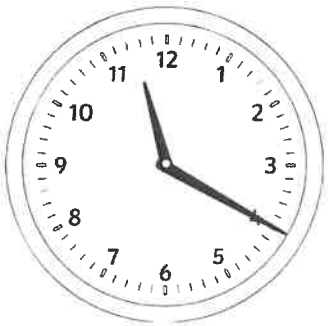

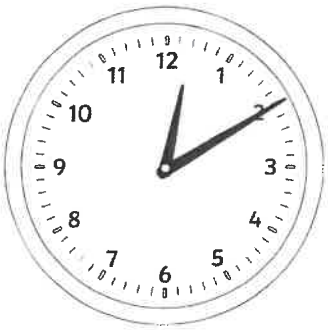

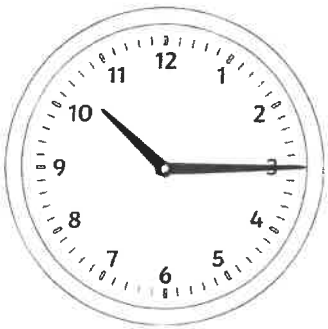

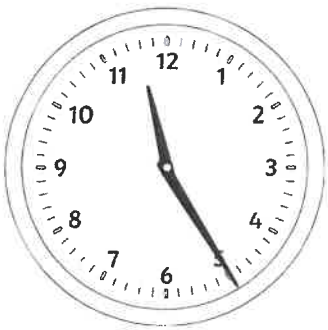

knights

Telling the Time

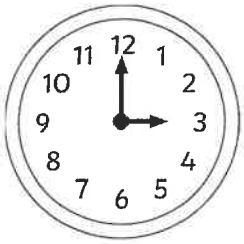

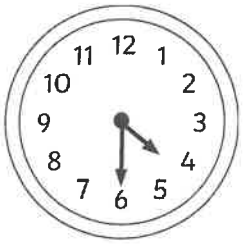

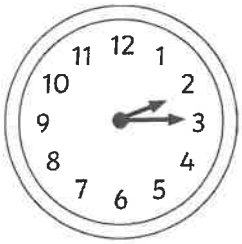

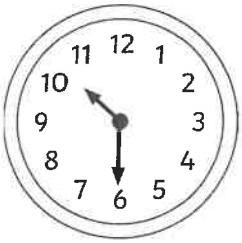

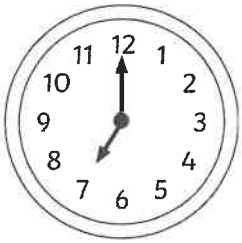

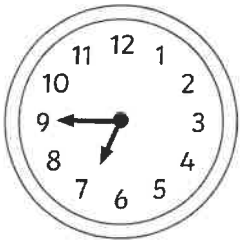

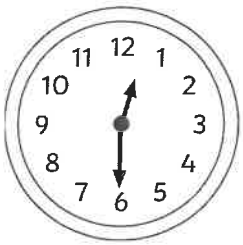

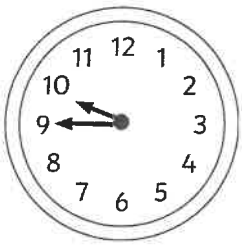

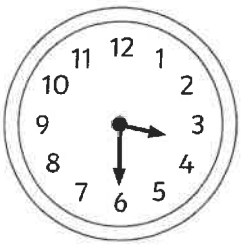

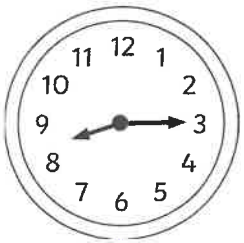

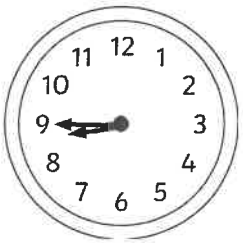

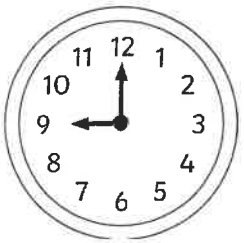

Write down the time each clock is showing on the line underneath.

twinkl

visit twinkl.com

Mermaids

Tell the Time: Writing the Time

Write the time shown on each clock.

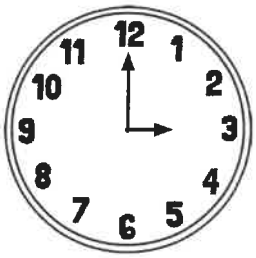

_____

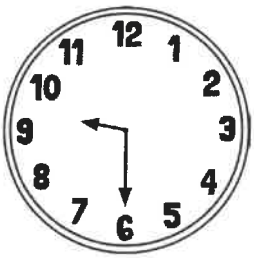

_____

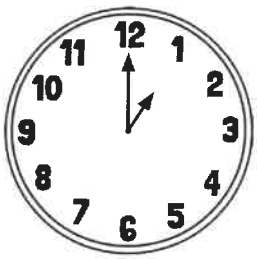

_____

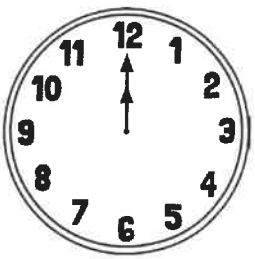

_____

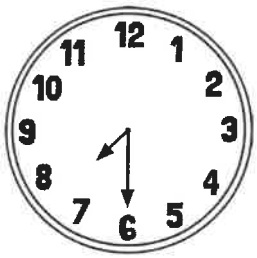

_____

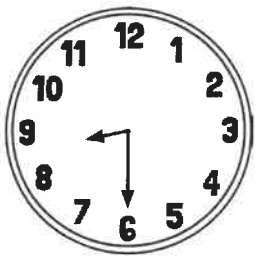

_____

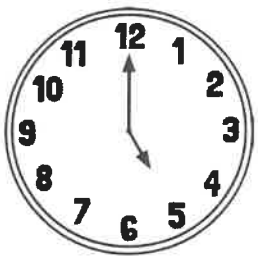

_____

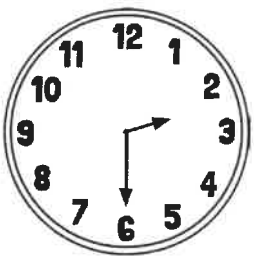

_____

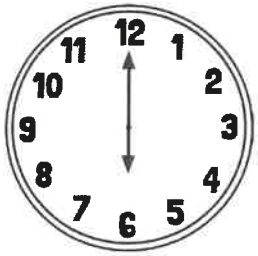

_____

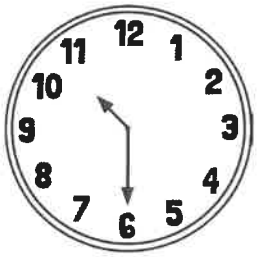

_____

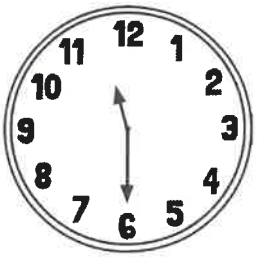

_____

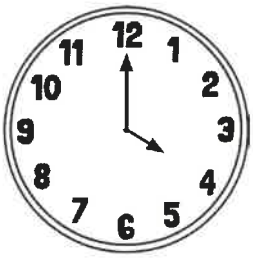

_____

visit twinkl.com

Pirares

Superheroes

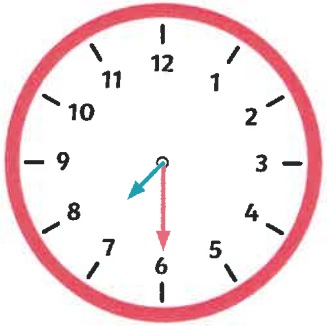

half past 2

half past 6

half past 7

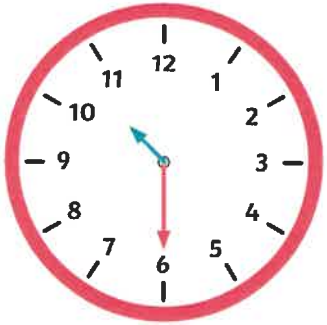

half past 10

half past 5

10 o'clock

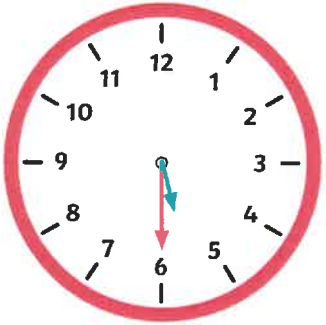

half past 7

12 o'clock

half past 5

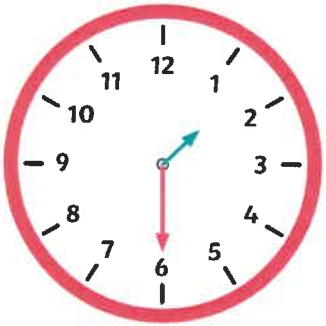

half past 12

half past 1

half past 2

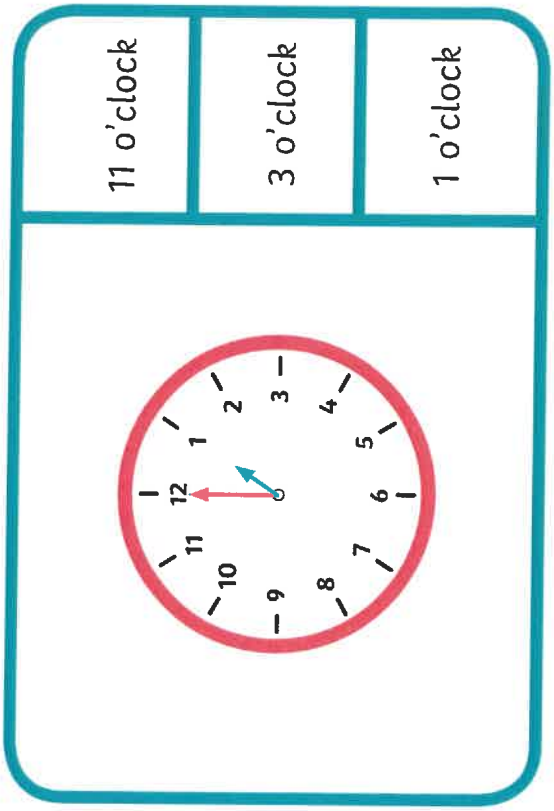
11 o'clock
3 o'clock
1 o'clock

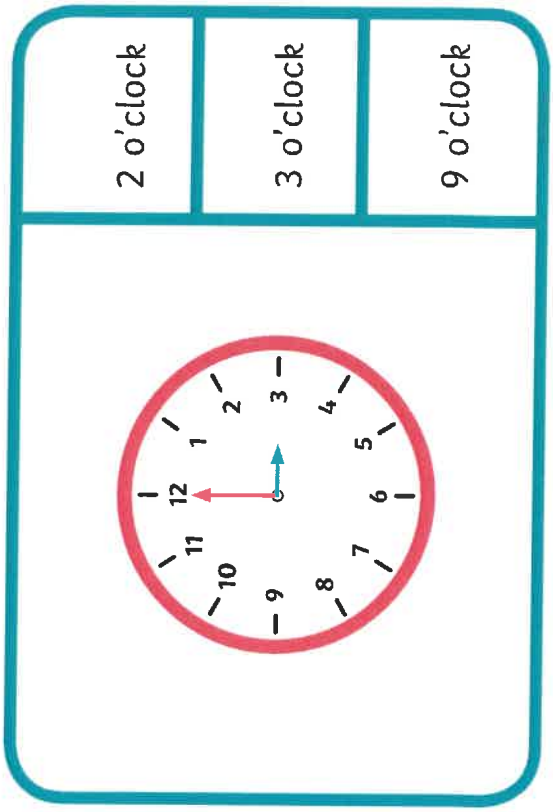
2 o'clock
3 o'clock
9 o'clock

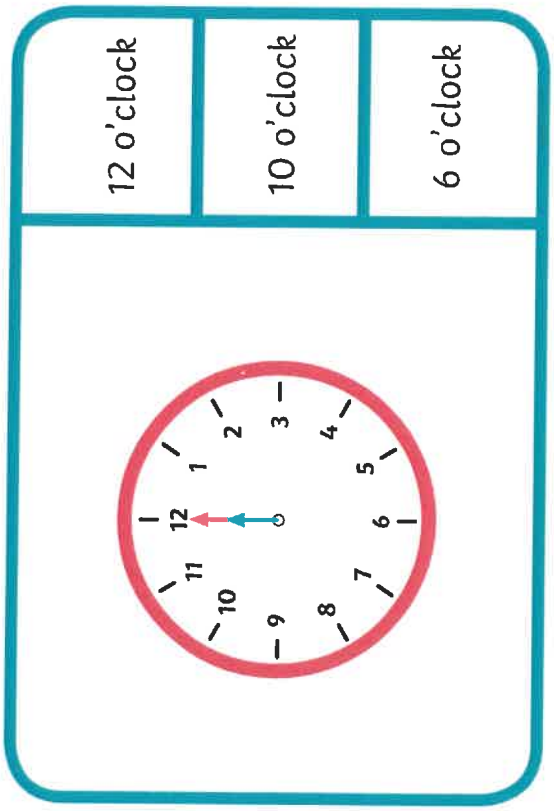
12 o'clock
10 o'clock
6 o'clock

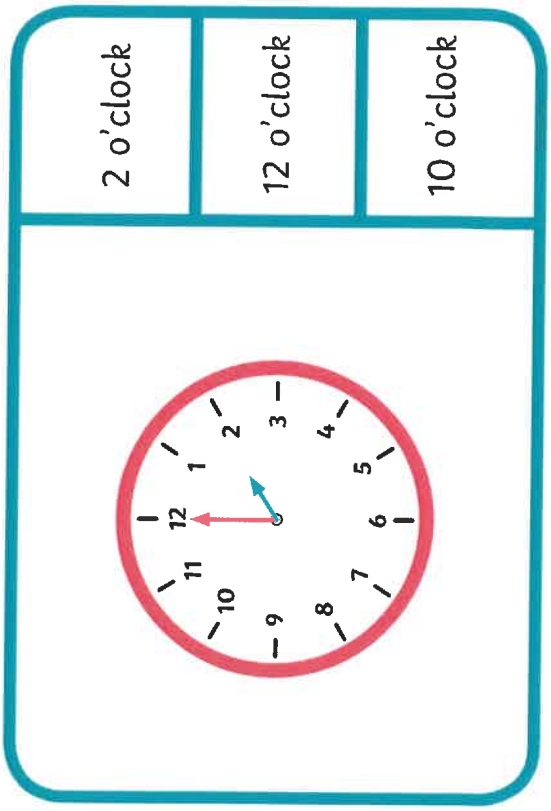
2 o'clock
12 o'clock
10 o'clock

Wizards.